BÜTÜN - YARIM

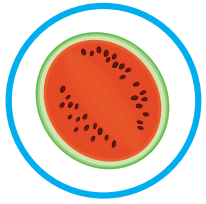

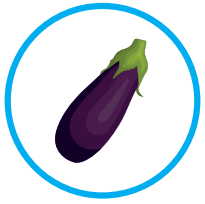

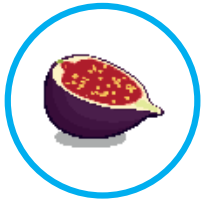

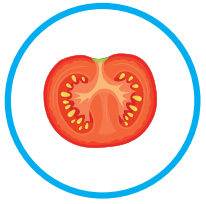

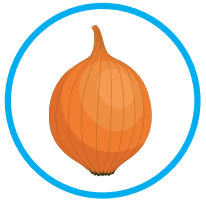

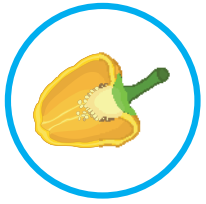

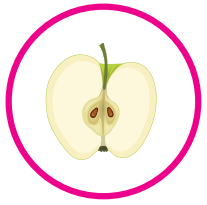

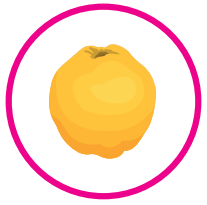

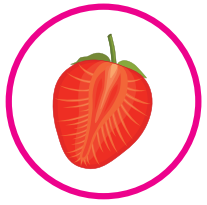

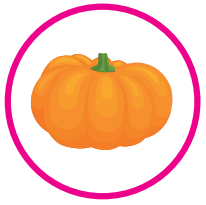

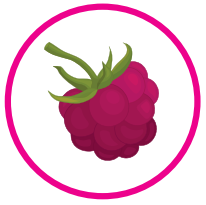

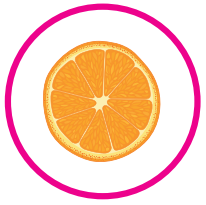

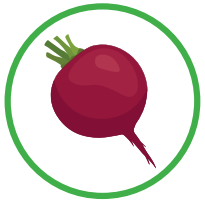

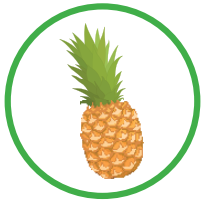

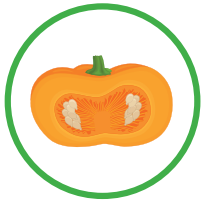

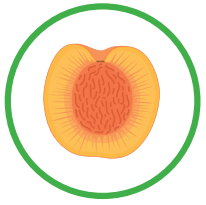

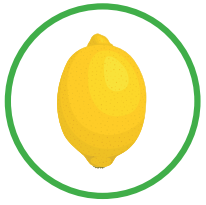

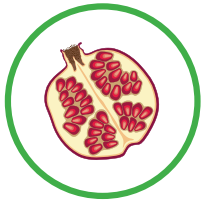

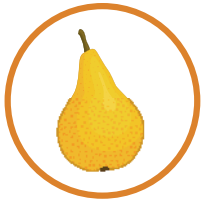

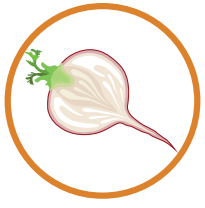

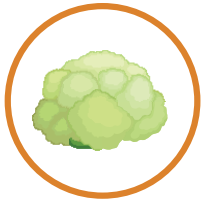

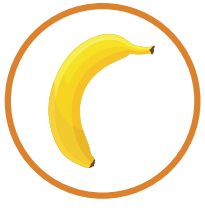

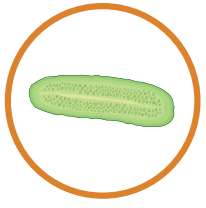

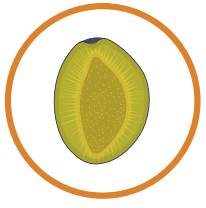

☞ Aşağıdaki görselleri inceleyiniz. Görsellerin altına bütün ya da yarım yazınız.

ilkokul1.com

BÜTÜN VE YARIM SAYISINI BULALIM

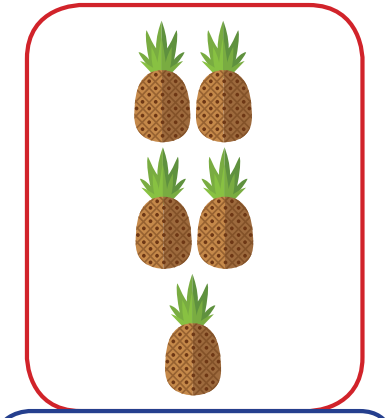

☞ Verilenlere göre, bütün ve yarım sayılarını doğru bir şekilde doldurunuz.

Bütün sayısı: .....

Yarım sayısı: .....

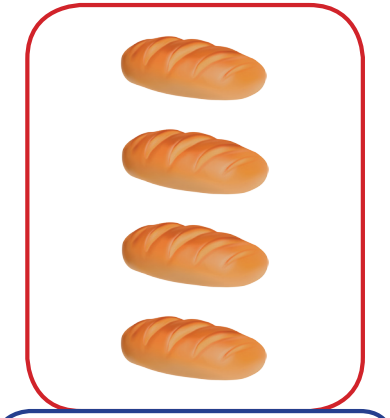

Bütün sayısı: .....

Yarım sayısı: .....

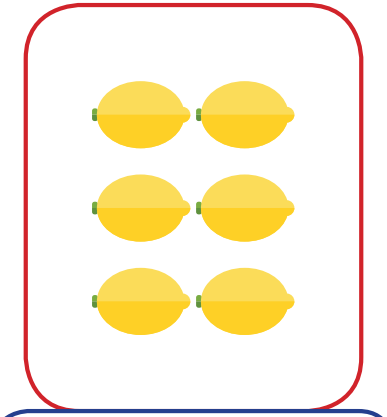

Bütün sayısı: .....

Yarım sayısı: .....

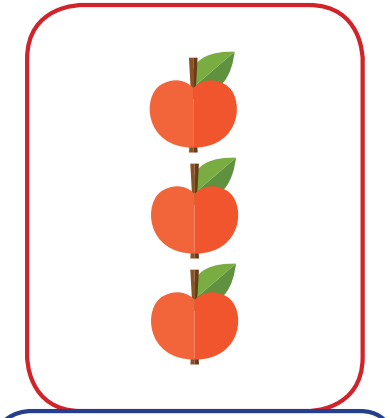

Bütün sayısı: .....

Yarım sayısı: .....

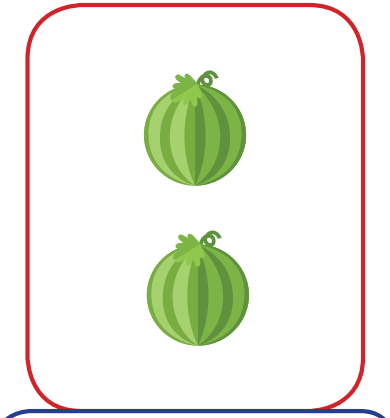

Bütün sayısı: .....

Yarım sayısı: .....

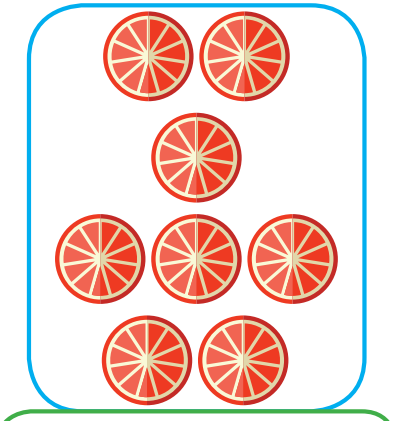

Yarım sayısı: .....

Bütün sayısı: .....

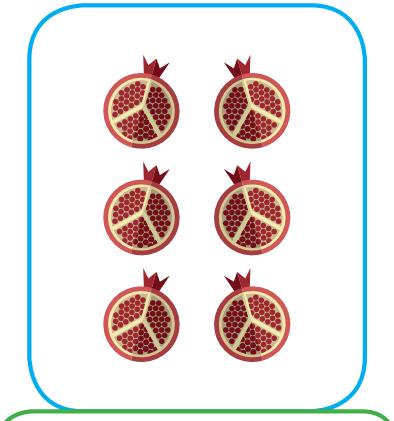

Yarım sayısı: .....

Bütün sayısı: .....

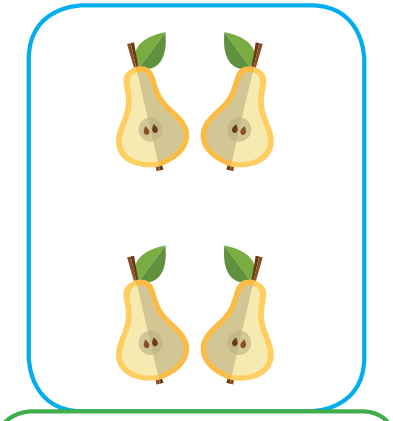

Yarım sayısı: .....

Bütün sayısı: .....

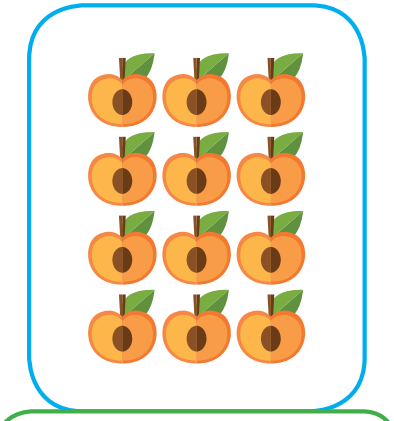

Yarım sayısı: .....

Bütün sayısı: .....

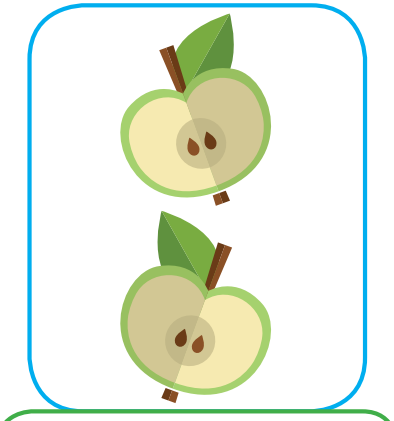

Yarım sayısı: .....

Bütün sayısı: .....

ilkokul1.com