● Aşağıdaki şekillerden bazılarının köşegenleri çizilebiliyor. Bu şekillerin köşegenlerini cetvelle çiziniz. Köşegen sayılarını yazınız.

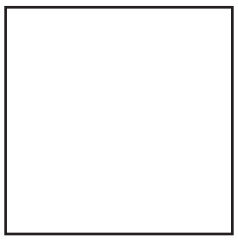

Köşegen Sayısı: .....

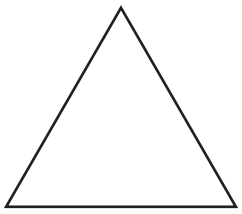

Köşegen Sayısı: .....

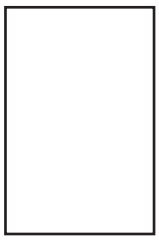

Köşegen Sayısı: .....

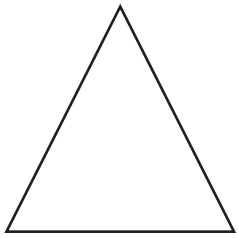

Köşegen Sayısı: .....

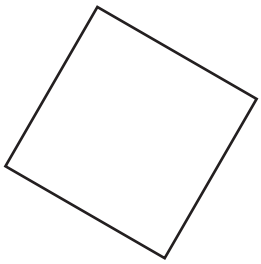

Köşegen Sayısı: .....

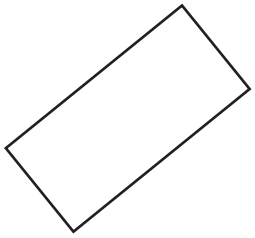

Köşegen Sayısı: .....

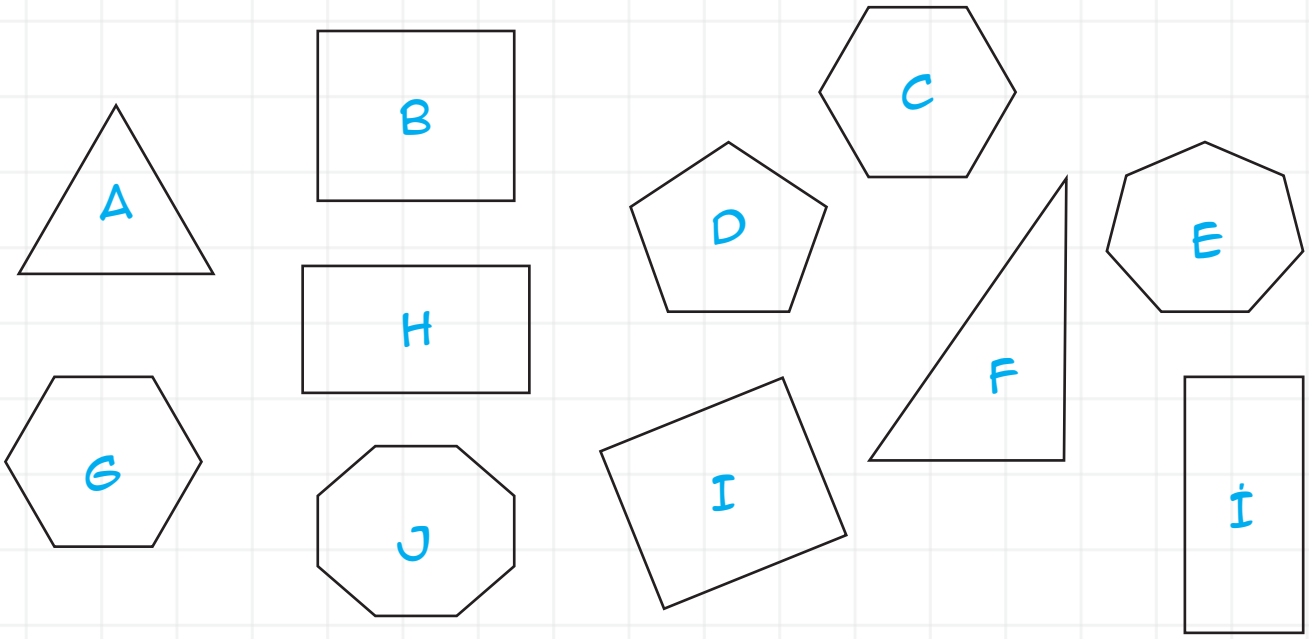

● Aşağıdaki geometrik şekilleri kenar sayılarına göre tabloda sınıflandırınız.

Üç Kenarlı Olanlar	Dört Kenarlı Olanlar	Beş Kenarlı Olanlar
Altı Kenarlı Olanlar	Yedi Kenarlı Olanlar	Sekiz Kenarlı Olanlar

ilkokul1.com