Adı: ..... Soyadı: .....

1. Aşağıda verilen örüntüleri inceleyelim. Örüntünün kuralını belirleyip örüntüde verilmeyen sayıları yazalım. Daha sonra elmalar boyayalım.

9 7 10 ..... 11 Kural: .....

14 23 ..... 41 50 Kural: .....

35 42 49 .... Kural: .....

51 48 45 .... Kural: .....

2. Aşağıda verilen örüntülerde kuralı bozan sayıları bulup boyayalım.

41 45 49 53 56 61 65 69 73

13 21 29 38 45 53 61 69 77

10 16 22 28 34 40 46 53 58

84 79 74 70 64 59 54 50 44

52 56 59 63 67 70 73 77 80